19/1/2021

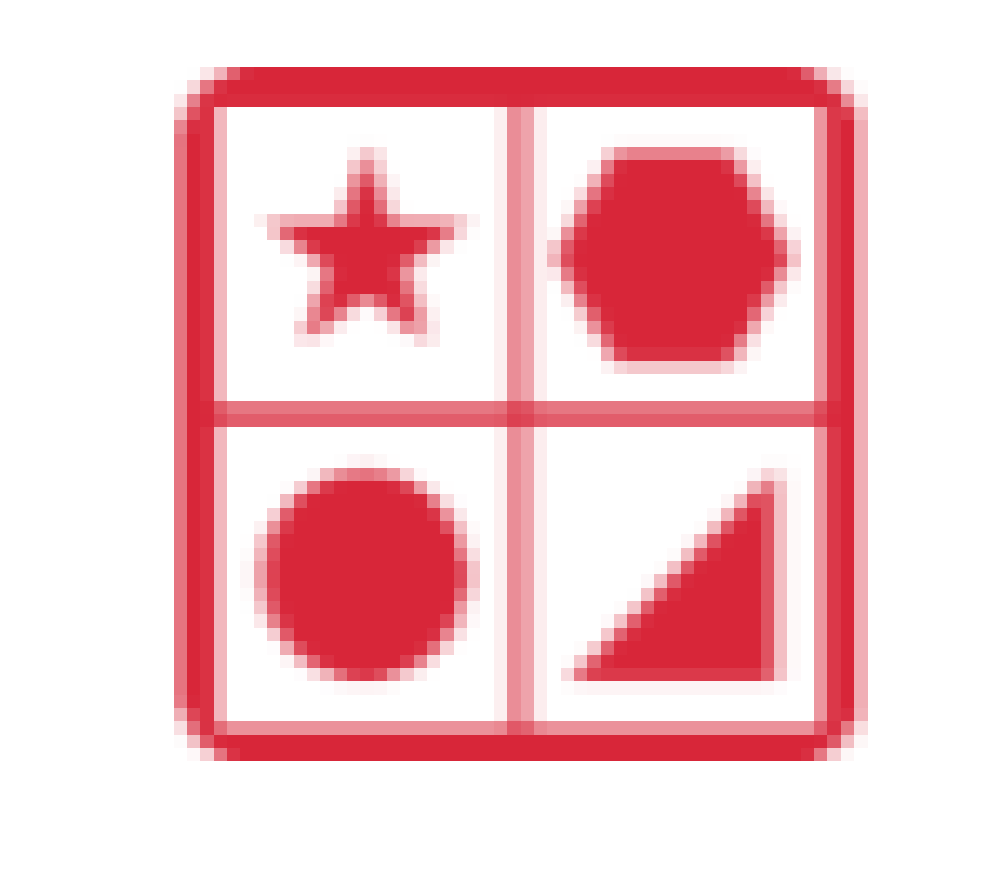

T: Can I sort items?

Look at the shape, how would you describe it?

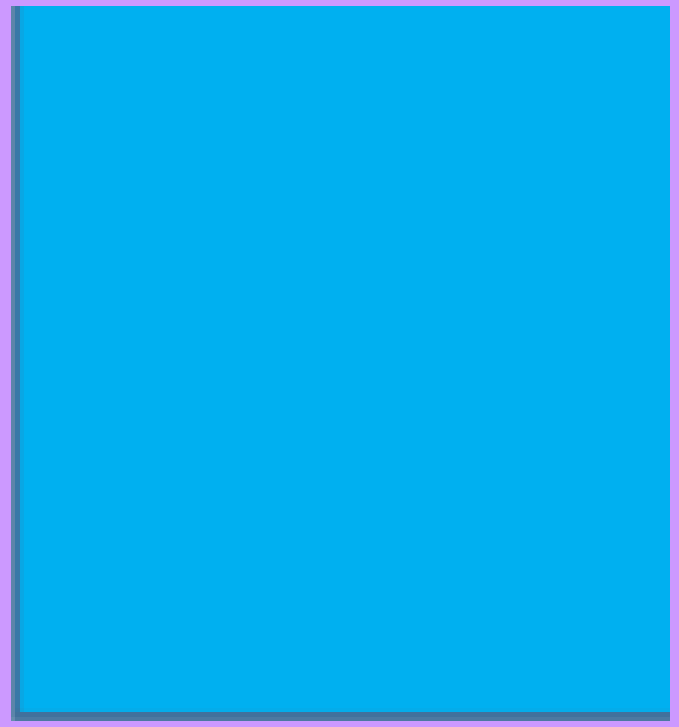

- What words could you use?
- Think about it's shape.
- Think about it's colour.
- Think about it's edges.
- Think about it's corners.

What did you come up with?

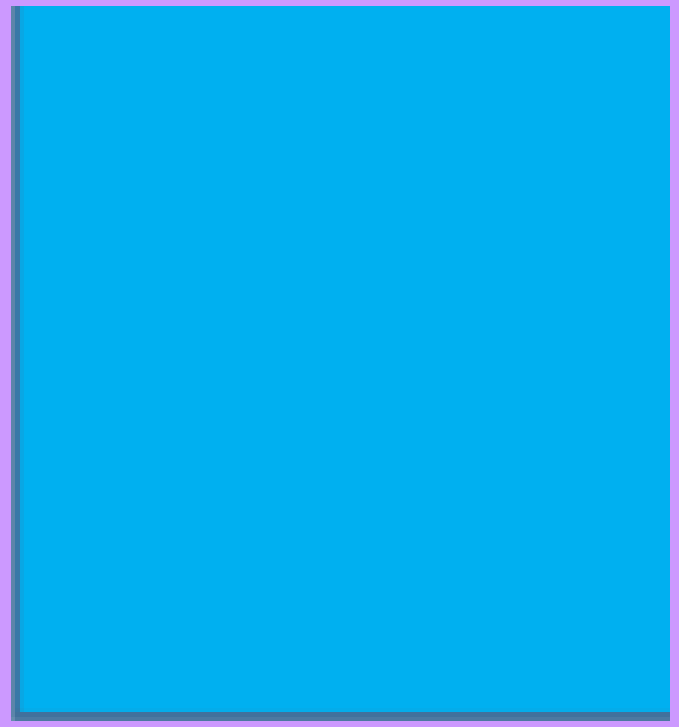

- Four sides
- Blue
- All sides are equal
- More than three sides
- Fewer than five sides.

Have a think of how you would describe the shapes on the next slides…

Triangle

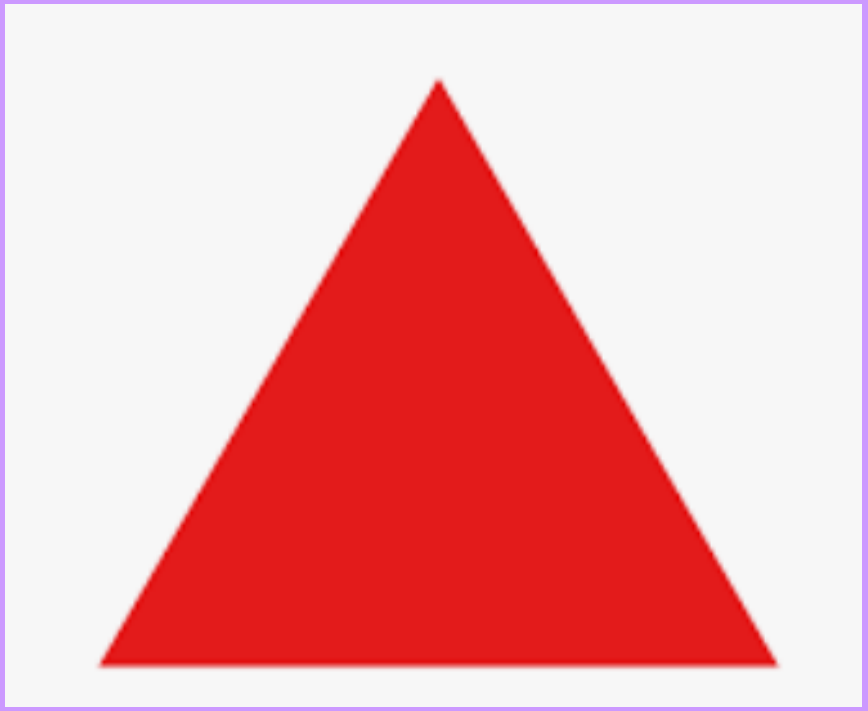

- What words could you use?
- Think about it's shape.
- Think about it's colour.
- Think about it's edges.
- Think about it's corners.

Rectangle

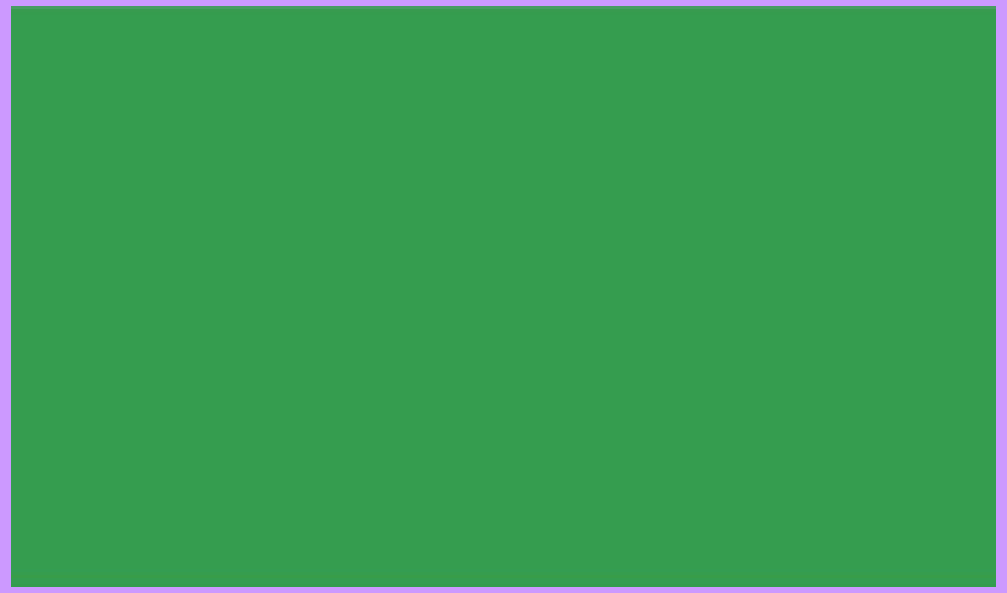

- What words could you use?
- Think about it's shape.
- Think about it's colour.
- Think about it's edges.
- Think about it's corners.

Circle

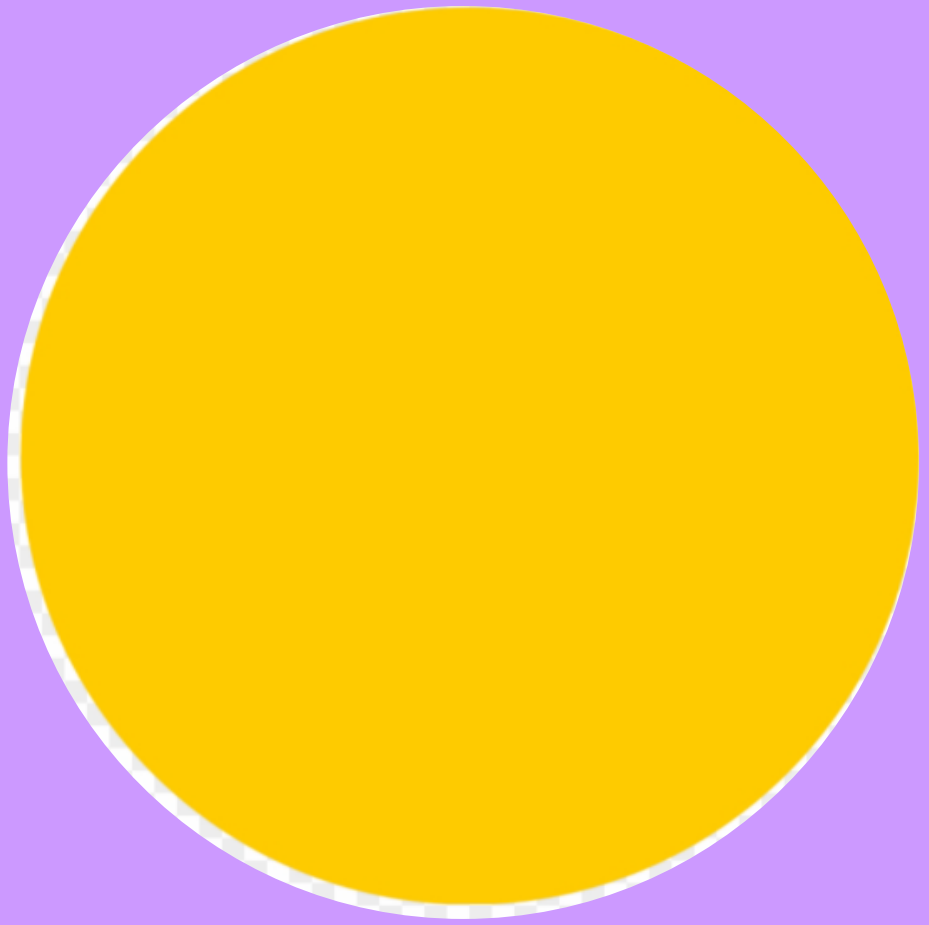

- What words could you use?
- Think about it's shape.
- Think about it's colour.
- Think about it's edges.
- Think about it's corners.

Have a think…

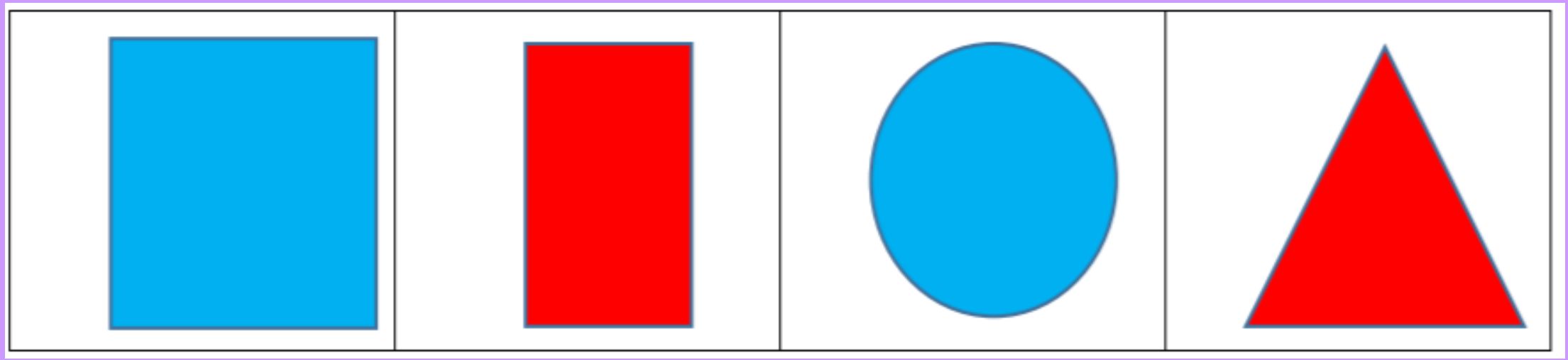

What 2 groups could we sort these into?

It doesn't have to be the same number in each pile.

Sorting objects into two groups

Task:

Using the worksheets, sort the shapes into two different groups.

Challenge:

I have set you a 2do on purple mash which involves sorting shapes into groups!